MATHEMATICS

Chapter 2: Polynomials

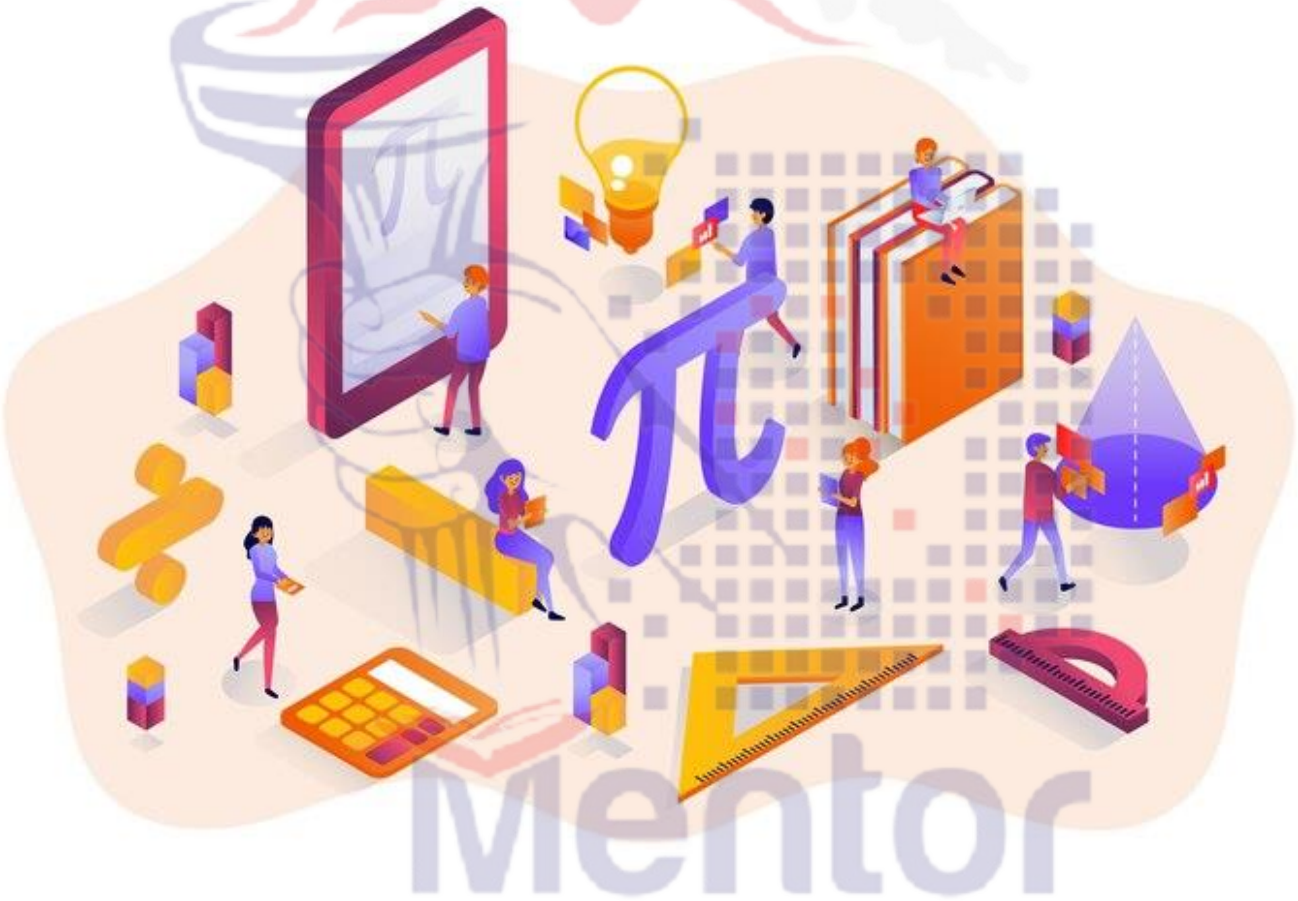

Polynomials

1. **What is a polynomial?**

   A **polynomial** p(x) in one variable x is an algebraic expression in x of the form $P(x) = a_n x^n + a_n\text{-}1x^{n-1} + a_{n-2}x^{n-2} + \ldots\ldots\ldots\ldots + a_2x^2 + a_1x + a_0$, where x is a variable

   i. a0, a1, a2 .....na are res pectively the coefficients of x0, x1, x2, x3, …… xn.

   ii. Each of a_nx^n, $a_{n-1}x^{n-1}$, $a_{n-2}x^{n-2}$, …… a_2x^2, a_1x, a_0, with $a_n \neq 0$, is called the term of a polynomial.

2. The highest exponent of the variable in a polynomial determines the **degree** of the polynomial.

3. Polynomials are algebraic expressions that consist of variables and coefficients. Variables are also sometimes called indeterminates. We can perform arithmetic operations such as addition, subtraction, multiplication and also positive integer exponents for polynomial expressions but not division by variable. An example of a polynomial with one variable is $x^2 + x - 12$. In this example, there are three terms: x2, x and -12.

   The word polynomial is derived from the Greek words 'poly' means 'many' and 'nominal' means 'terms', so altogether it said "many terms". A polynomial can have any number of terms but not infinite. Learn about degree, terms, types, properties, polynomial functions in this article.

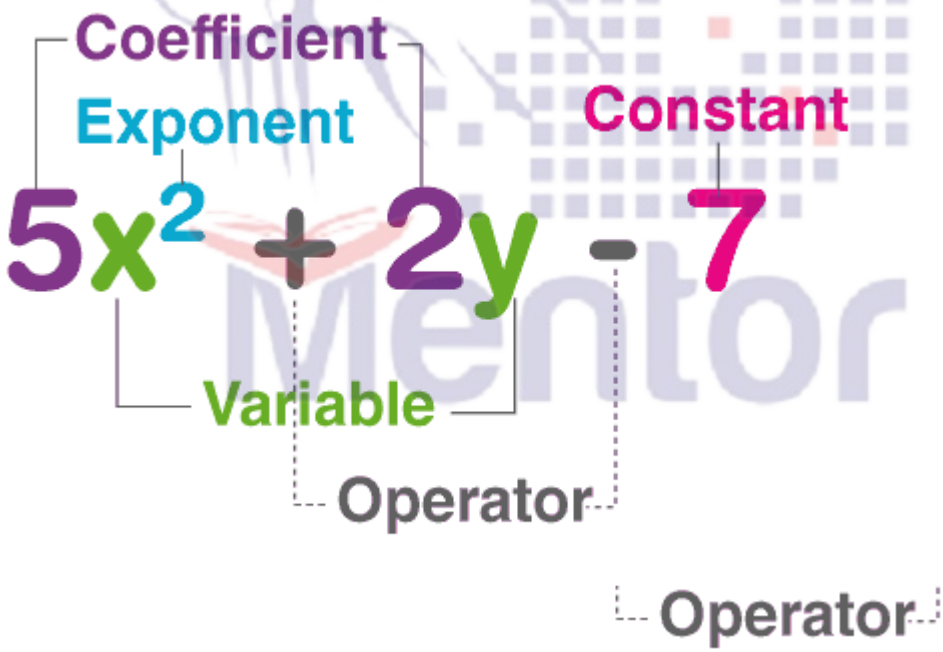

4. **Types of polynomials**

   i. A polynomial of degree zero is called a **constant polynomial**. Examples: $-9x^0, \frac{8}{14}$.

Mentor DEDICATED ACADEMY PVT LTD NEET I JEE I FOUNDATION I BOARD

ii. A polynomial of degree one is called a **linear polynomial**. It is of the form $ax + b$.

Examples: $x - 2$, $4y + 89$, $3x - z$.

iii. A polynomial of degree two is called a **quadratic polynomial**. It is of the form $ax^2 + bx + c$, where a, b, c are real numbers and $a \neq 0$.

Examples: $x^2 - 2x + 5$, $x^2 - 3x$ etc.

iv. A polynomial of degree 3 is called a **cubic polynomial** and has the general form $ax^3 + bx^2 + cx + d$.

For example: $x^3 + 2x^2 - 2x + 5$ etc.

Monomial: A monomial is an expression which contains only one term. For an expression to be a monomial, the single term should be a non-zero term. A few examples of monomials are:

- $5x$
- 3
- $6a^4$
- $-3xy$

Binomial: A binomial is a polynomial expression which contains exactly two terms. A binomial can be considered as a sum or difference between two or more monomials. A few examples of binomials are:

- $-5x + 3$,
- $6a^4 + 17x$
- $xy^2 + xy$

Trinomial

A trinomial is an expression which is composed of exactly three terms. A few examples of trinomial expressions are:

- $-8a^4 + 2x + 7$
- $4x^2 + 9x + 7$

5. **Value of the polynomial**

If $p(x)$ is a polynomial in x, and k is a real number then the value obtained after replacing x by k in $p(x)$ is called the value of $p(x)$ at $x = k$ which is denoted by $p(k)$.

6. **Zero of a polynomial**

- A real number k is said to be the **zero** of the polynomial $p(x)$, if $p(k) = 0$.
- Zeroes of the polynomial can be obtained by solving the equation $p(x) = 0$.

- It is possible that a polynomial may not have a real zero at all.
- For any linear polynomial ax + b, the zero is given by the expression (-b/a) = -(constant term)/(Coefficient of x).

7. **Number of zeroes of a polynomial**

- The number of real zeros of the polynomial is the number of times its graph touches or intersects x- axis.
- The graph of a polynomial p(x) of degree n intersects or touches the x-axis at at most n points.
- A polynomial of degree n has at most **n distinct real zeroes.**

8. **A linear polynomial has at most one real zero**.

Linear Polynomial having **no zero**.	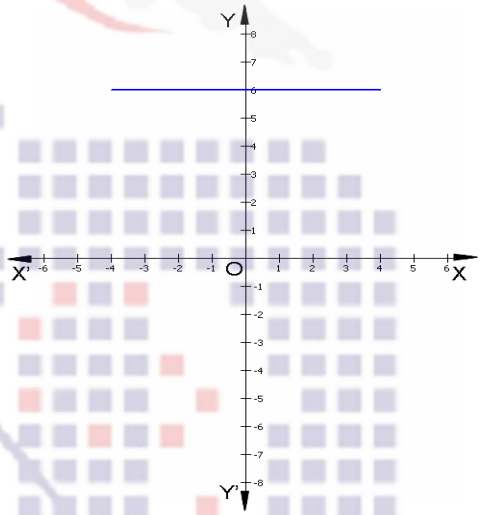
Linear Polynomial having **one zero**.	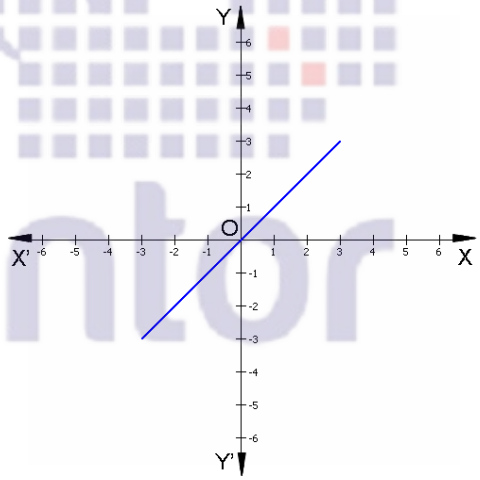

9. **A quadratic polynomial has at most two real zeroes.**

Quadratic Polynomial having no zeroes.	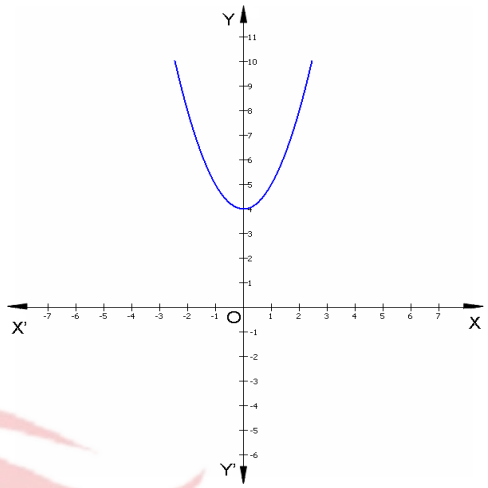
Quadratic Polynomial having one zero.	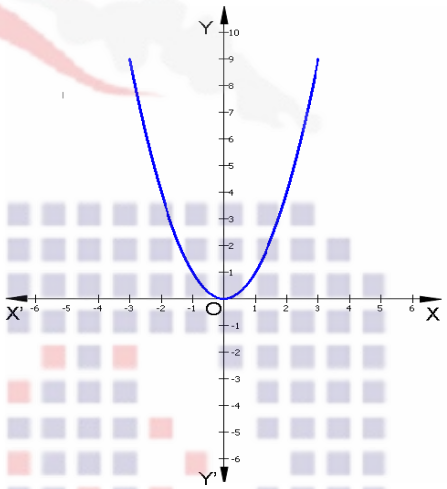
Quadratic Polynomial having two zeroes.	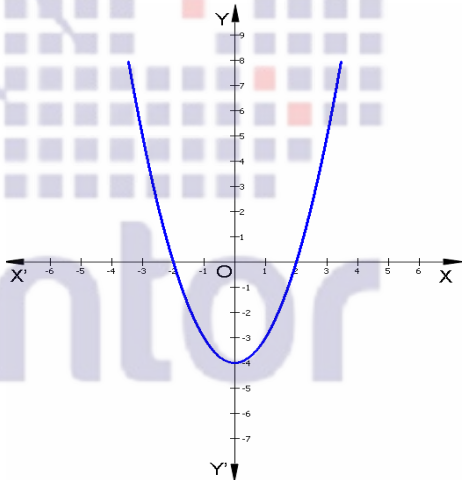

10. **A cubic polynomial has at most three real zeroes.**

Cubic Polynomial having no zeroes.	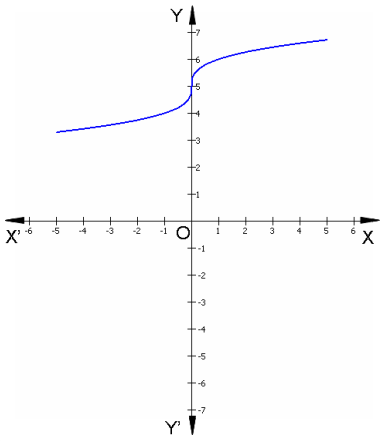
Cubic Polynomial having one zero.	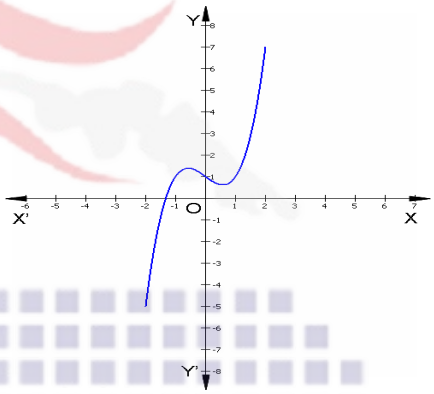
Cubic Polynomial having one zeroes.	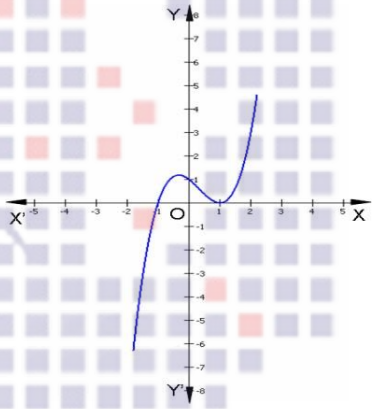
Cubic Polynomial having three zeroes.	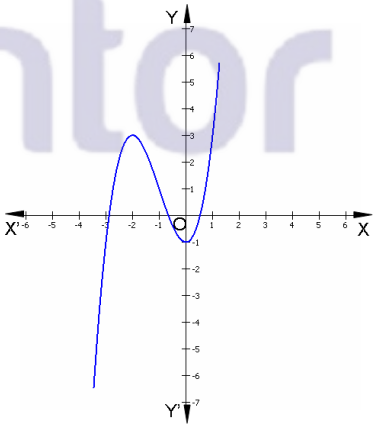

11. **Relationship between zeroes and coefficients** of a polynomial:

i. For a linear polynomial ax + b, a ≠ 0, the zero is $x = \frac{-b}{a}$. It can be observed that:

$$\frac{-b}{a} = -\frac{\text{constant term}}{\text{Coefficient of x}}$$

ii. For a **quadratic polynomial** $ax^2 + bx + c$, a ≠ 0,

Sum of the zeroes $= -\frac{b}{a} = -\frac{\text{Coefficient of x}}{\text{Coefficient of x}^2}$

Product of the zeroes $= -\frac{c}{a} = \frac{\text{constant term}}{\text{CCoefficient of x}^2}$

iii. For a **cubic polynomial** $ax^3 + bx^2 + cx + d = 0$, a ≠ 0,

Sum of zeroes $= \frac{-b}{a} = -\frac{\text{Coefficient of x}^2}{\text{Coefficient of x}^3}$

Sum of the product of zeroes taken two at a time $= \frac{c}{a} = \frac{\text{Coefficient of x}}{\text{Coefficient of x}^3}$

Product of zeroes $= -\frac{d}{a} = -\frac{\text{Constant term}}{\text{Coefficient of x}^3}$

12. The quadratic **polynomial** whose sum of the zeroes $= (\alpha + \beta)$ and product of zeroes $= (\alpha\beta)$ is given by: k $[x^2 - (\alpha + \beta)x + (\alpha\beta)]$, where k is real.

If a, b and g are the zeroes of a cubic polynomial f (x)= $ax^3 + bx^2 + cx + d$, $a^1 0$, then

f(x) = k (x - a)(x−b) (x−g)

f (x)= k $\{x^3 - (a + b + g)x^2 + (ab + bg + ga)x - abg\}$, where k is any non-zero real number.

13. Process of **dividing** a polynomial f(x) by another polynomial g(x) is as follows:

Step 1: To obtain the first term of the quotient, divide the highest degree term of the dividend by the highest degree term of the divisor. Then carry out the division process.

Step 2: To obtain the second term of the quotient, divide the highest degree term of the new dividend by the highest degree term of the divisor. Then again carry out the division process

Step 3: Continue the process till the degree of the new dividend is less that the degree of the divisor. This will be called the remainder.

14. **Division Algorithm for polynomials:** If f(x) and g(x) are any two polynomials, where g(x) ≠ 0, then there exists the polynomials q(x) and r(x) such that f(x) = g(x) q(x) + r(x), where r(x) = 0 or degree of r(x) < degree of g(x)

So, q(x) is the quotient and r(x) is the remainder obtained when the polynomial f(x) is divided by the polynomial g(x).

15. **Factor** of the polynomial

If f(x) = g(x) q(x) + r(x) and r(x) = 0, then polynomial g(x) is a **factor of the polynomial** f(x).

16. **Finding** zeroes of a polynomial using division algorithm

Division algorithm can also be used to find the **zeroes of a polynomial**. For example, if 'a' and 'b' are two zeroes of a fourth degree polynomial f(x), then other two zeroes can be found out by dividing f(x) by (x-a)(x-b).

17. **Properties**

Some of the important properties of polynomials along with some important polynomial theorems are as follows:

Property 1: Division Algorithm

If a polynomial P(x) is divided by a polynomial G(x) results in quotient Q(x) with remainder R(x), then,

$$P(x) = G(x) \bullet Q(x) + R(x)$$

Property 2: Bezout's Theorem

Polynomial P(x) is divisible by binomial (x – a) if and only if P(a) = 0.

Property 3: Remainder Theorem

If P(x) is divided by (x – a) with remainder r, then P(a) = r.

Property 4: Factor Theorem

A polynomial P(x) divided by Q(x) results in R(x) with zero remainders if and only if Q(x) is a factor of P(x).

Property 5: Intermediate Value Theorem

If P(x) is a polynomial, and P(x) ≠ P(y) for (x < y), then P(x) takes every value from P(x) to P(y) in the closed interval [x, y].

Property 6

The addition, subtraction and multiplication of polynomials P and Q result in a polynomial where,

$$\text{Degree } (P \pm Q) \leq \text{Degree } (P \text{ or } Q)$$

$$\text{Degree } (P \times Q) = \text{Degree } (P) + \text{Degree}(Q)$$

Property 7

If a polynomial P is divisible by a polynomial Q, then every zero of Q is also a zero of P.

Property 8

If a polynomial P is divisible by two coprime polynomials Q and R, then it is divisible by (Q • R).

Mentor
DEDICATED ACADEMY PVT LTD
NEET I JEE I FOUNDATION I BOARD

Class : 10th mathematics
Chapter-2 : Polynomials

Polynomials

Division Algorithm

If $p(x)$ and $g(x)$ are two polynomials with $g(x) \neq 0$, then –
$p(x) = g(x) \times q(x) + r(x)$
where, $r(x) = 0$ or degree of $r(x)$ < degree of $g(x)$

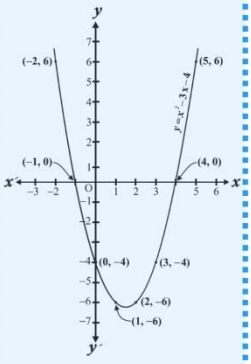

Graphical Representation Quadratic Polynomials

Parabola

$y = x^2 - 3x - 4$

Degree of Polynomials

Highest power of x in Polynomial, $p(x)$

Types

Polynomial	Degree	General Form
Linear	1	$ax+b$
Quadratic	2	ax^2+bx+c, $a \neq 0$
Cubic	3	ax^3+bx^2+cx+d, $a \neq 0$

Relationship-Zeroes and Coefficient of Polynomials

Quadratic

α and β are zeroes of Quadratic Polynomial
$ax^2 + bx + c$
Then, Sum of zeroes,
$\alpha + \beta = -\frac{b}{a}$
Product of zeroes
$\alpha\beta = \frac{c}{a}$

Cubic

α, β and γ are zeroes of Cubic Polynomial
$ax^3 + bx^2 + cx + d$
Sum of zeroes,
$\alpha + \beta + \gamma = -\frac{b}{a}$
Sum of products of the zeroes taken two at a time
$\alpha + \beta + \gamma = -\frac{b}{a}$
Sum of products of the zeroes taken two at a time
$\alpha\beta + \beta\gamma + \gamma\alpha = \frac{c}{a}$
Product of zeroes
$\alpha\beta\gamma = -\frac{d}{a}$

Zeroes of Polynomial Graphically

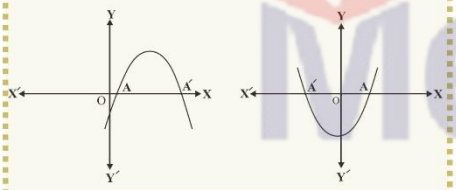

Case 1 - Graph cuts x-axis at 2 points

Numbers of Zeroes 2

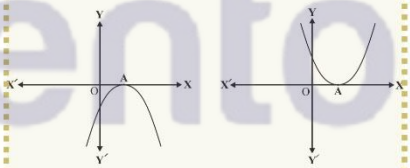

Case 2 - Graph cuts x-axis at exactly one point

Numbers of Zeroes 1

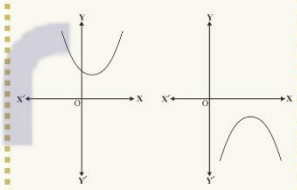

Case 3 - Graph does not cut x-axis

Numbers of Zeroes 0

Important Questions

Multiple Choice questions-

1. If one zero of the quadratic polynomial $x^2 + 3x + k$ is 2, then the value of k is

(a) 10

(b) -10

(c) 5

(d) -5

2. If the zeroes of the quadratic polynomial $x^2 + (a + 1) x + b$ are 2 and -3, then

(a) a = -7, b = -1

(b) a = 5, b = -1

(c) a = 2, b = -6

(d) a – 0, b = -6

3. The number of polynomials having zeroes as -2 and 5 is

(a) 1

(b) 2

(c) 3

(d) more than 3

4. If one of the zeroes of the cubic polynomial $x3 + ax^2 + bx + c$ is -1, then the product of the other two zeroes is

(a) b – a + 1

(b) b – a – 1

(c) a – b + 1

(d) a – b – 1

5. The zeroes of the quadratic polynomial $x^2 + 99x + 127$ are

(a) both positive

(b) both negative

(c) one positive and one negative

(d) both equal

5. The zeroes of the quadratic polynomial $x^2 + kx + k$, k? 0,

(a) cannot both be positive

(b) cannot both be negative

(c) are always unequal

(d) are always equal

6. If the zeroes of the quadratic polynomial $ax^2 + bx + c$, c # 0 are equal, then

(a) c and a have opposite signs

(b) c and b have opposite signs

(c) c and a have the same sign

(d) c and b have the same sign

7. If one of the zeroes of a quadratic polynomial of the form $x^2 + ax + b$ is the negative of the other, then it

(a) has no linear term and the constant term is negative.

(b) has no linear term and the constant term is positive.

(c) can have a linear term but the constant term is negative.

(d) can have a linear term but the constant term is positive.

8. The number of polynomials having zeroes as 4 and 7 is

(a) 2

(b) 3

(c) 4

(d) more than 4

9. A quadratic polynomial, whose zeores are -4 and -5, is

(a) x^2-9x + 20

(b) $x^2 + 9x + 20$

(c) $x^2-9x- 20$

(d) $x^2 + 9x- 20$

10. The zeroes of the quadratic polynomial $x^2 + 1750x + 175000$ are

(a) both negative

(b) one positive and one negative

(c) both positive

(d) both equal

Very Short Questions:

1. What will the quotient and remainder be on division of $ax^2 + bx + c$ by $px^2 + qx^2 + rx + 5$, $p \neq 0$?
2. If on division of a polynomial p(x) by a polynomial g(x), the quotient is zero, what is the relation between the degrees of p(x) and g(x)?
3. Can $x – 2$ be the remainder on division of a polynomial p(x) by $x + 3$?
4. Find the quadratic polynomial whose zeros are -3 and 4.
5. If one zero of the quadratic polynomial $x^2 – 5x – 6$ is 6 then find the other zero.
6. If both the zeros of the quadratic polynomial $ax^2 + bx + c$ are equal and opposite in sign, then find the value of b.
7. What number should be added to the polynomial $x^2 – 5x + 4$, so that 3 is the zero of the polynomial?
8. Can a quadratic polynomial $x^2 + kx + k$ have equal zeros for some odd integer $k > 1$?
9. If the zeros of a quadratic polynomial $ax^2 + bx + c$ are both negative, then can we say a, b and c all have the same sign? Justify your answer.
10. If the graph of a polynomial intersects the x-axis at only one point, can it be a quadratic polynomial?
11. If the graph of a polynomial intersects the x-axis at exactly two points, is it necessarily a quadratic polynomial?

Mentor
DEDICATED ACADEMY PVT LTD
NEET I JEE I FOUNDATION I BOARD

Short Questions :

1. If one of the zeros of the quadratic polynomial $f(x) = 4x^2 – 8kx – 9$ is equal in magnitude but opposite in sign of the other, find the value of k.

2. If one of the zeros of the quadratic polynomial $(k – 1)x^2 + kx + 1$ is -3 then find the value of k.

3. If 1 is a zero of the polynomial $p(x) = ax^2 – 3(a – 1)x -1$, then find the value of a.

4. If α and β are zeros of polynomial $p(x) = x^2 – 5x + 6$, then find the value of α + B – 3aß.

5. Find the zeros of the polynomial $p(x) = 4x^2 – 12x + 9$.

6. What must be subtracted from $p(x) = 8x^4 + 14x^3 – 2x^2 + 7x – 8$ so that the resulting polynomial is exactly divisible by $g(x) = 4x^2 + 3x – 2$?

7. What must be added to $f(x) = 4x^4 + 2x^3 – 2x^2 + x – 1$ so that the resulting polynomial is divisible by $g(x) = x^2 + 2x – 3$?

8. Obtain the zeros of quadratic polynomial $3x^2 – 8x + 4√3$ and verify the relation between its zeros and coefficients.

9. If α and β are the zeros of the polynomial 6y2 – 7y + 2, find a quadratic polynomial whose zeros are $\frac{1}{\alpha}$ and $\frac{1}{\beta}$.

10. If one zero of the polynomial $3x^2 – 8x + 2k + 1$ is seven times the other, find the value of k.

Long Questions :

1. Verify that the numbers given alongside the cubic polynomial below are their zeros. Also verify the relationship between the zeros and the coefficients.

   $x^3 – 4x^2 + 5x – 2$; 2,1,1

2. Find a cubic polynomial with the sum of the zeros, sum of the products of its zeros taken two at a time, and the product of its zeros as 2, -7, -14 respectively.

3. Find the zeros of the polynomial $f(x) = x3 – 5x^2 – 2x + 24$, if it is given that the product of its two zeros is 12.

4. If the remainder on division of $x^3 – kx^2 + 13x – 21$ by $2x – 1$ is -21, find the quotient and the value of k. Hence, find the zeros of the cubic polynomial $x^3 – kx^2 + 13x$.

5. Obtain all other zeros of $3x^4 + 6x^3 - 2x^2 - 10x - 5$, if two of its zeros are $\sqrt{\frac{5}{3}}$ and $-\sqrt{\frac{5}{3}}$.

6. Given that √2 is a zero of the cubic polynomial $6x^3 + \sqrt{2}x^2 - 10x - 4\sqrt{2}$, find its other zeros.

7. If α, β, γ bezerosofpo1ynomial $6x^3 + 3x^2 - 5x + 1$, then find die value of α-1 + β-1 + γ-1.

8. Find the zeros of the polynomial $f(x) = -12x^2 + 39x - 28$, if it is given that the zeros are in AP.

Case Study Questions:

1.

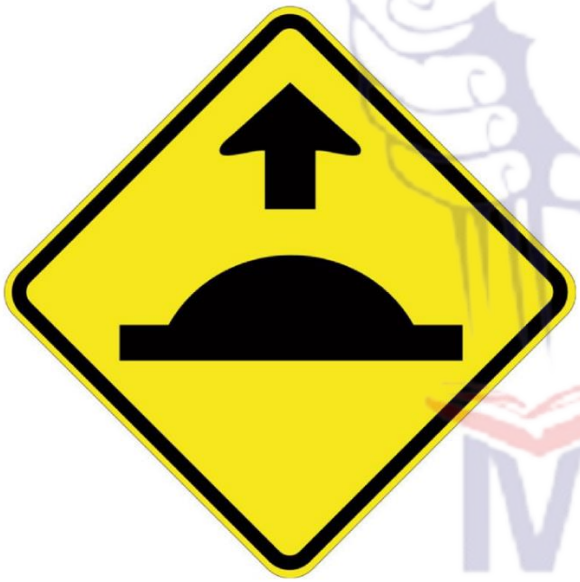

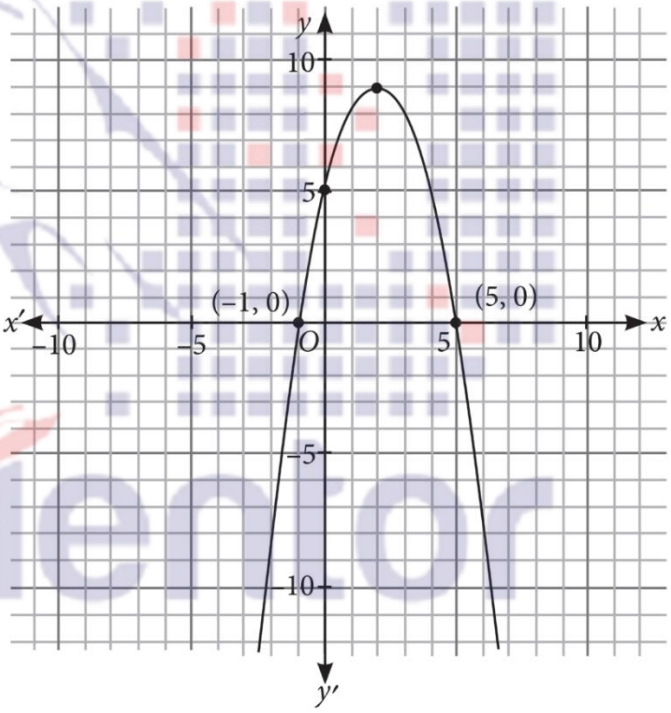

ABC construction company got the contract of making speed humps on roads. Speed humps are parabolic in shape and prevents overspeeding, minimise accidents and gives a chance for pedestrians to cross the road. The mathematical representation of a speed hump is shown in the given graph.

Based on the above information, answer the following questions.

i. The polynomial represented by the graph can be ____ polynomial.

a. Linear
b. Quadratic

c. Cubic
d. Zero

ii. The zeroes of the polynomial represented by the graph are:

a. 1, 5
b. 1, -5
c. -1, 5
d. -1, -5

iii. Sum of zeroes of the polynomial represented by the graph are:

a. 4
b. 5
c. 6
d. 7

iv. If α and β are the zeroes of the polynomial represented by the graph such that β > α, β > α, then |8 α + β| = |8 α + β| =

a. 1
b. 2
c. 3
d. 4

v. The expression of the polynomial represented by the graph is:

a. $x^2 - 4x - 5$
b. $x^2 + 4x + 5$
c. $x^2 + 4x - 5$
d. $-x^2 + 4x + 5$

2.

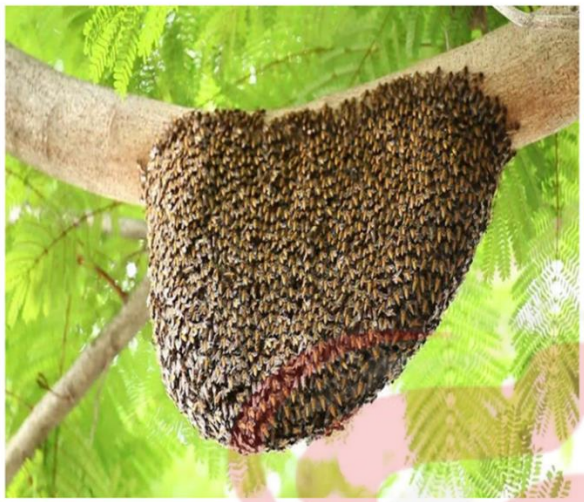

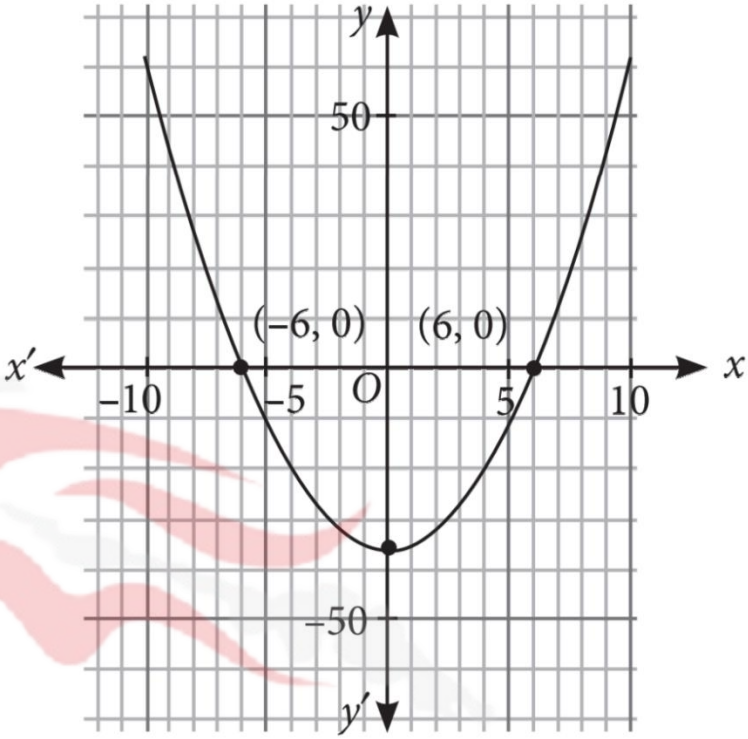

While playing in garden, Sahiba saw a honeycomb and asked her mother what is that. She replied that it's a honeycomb made by honey bees to store honey. Also, she told her that the shape of the honeycomb formed is parabolic. The mathematical representation of the honeycomb structure is shown in the graph .

Based on the above information, answer the following questions.

i. Graph of a quadratic polynomial is _____ in shape.

a. Straight line.
b. Parabolic.
c. Circular.
d. None of these.

ii. The expression of the polynomial represented by the graph is:

a. $x^2 - 49$
b. $x^2 - 64$
c. $x^2 - 36$
d. $x^2 - 81$

iii. Find the value of the polynomial represented by the graph when x = 6.

a. -2
b. -1
c. 2
d. 1

iv. The sum of zeroes of the polynomial $x^2 + 2x - 3$ is:

a. -1
b. -2

c. 2
d. 1

v. If the sum of zeroes of polynomial $at^2 + 5t + 3a$ is equal to their product, then find the value of a.

a. -5
b. -3
c. 5353
d. −53−53

Assertion reason questions-

1. ***Directions:*** In the following questions, a statement of assertion (A) is followed by a statement of reason (R). Mark the correct choice as:
   (a) Both assertion (A) and reason (R) are true and reason (R) is the correct explanation of assertion (A).
   (b) Both assertion (A) and reason (R) are true but reason (R) is not the correct explanation of assertion (A).
   (c) Assertion (A) is true but reason (R) is false.
   (d) Assertion (A) is false but reason (R) is true.

Assertion: $x^2 + 7x + 12$ has no real zeroes.

Reason: A quadratic polynomial can have at the most two zeroes.

2. ***Directions:*** In the following questions, a statement of assertion (A) is followed by a statement of reason (R). Mark the correct choice as:
   (a) Both assertion (A) and reason (R) are true and reason (R) is the correct explanation of assertion (A).
   (b) Both assertion (A) and reason (R) are true but reason (R) is not the correct explanation of assertion (A).
   (c) Assertion (A) is true but reason (R) is false.
   (d) Assertion (A) is false but reason (R) is true.

Assertion: If the sum of the zeroes of the quadratic polynomial x^2-2kx+8 is 2 then value of k is 1.
Reason: Sum of zeroes of a quadratic polynomial ax^2+bx+c is -b/a

Answer Key-

Multiple Choice questions-

1. (b) -10

2. (d) a – 0, b = -6
3. (d) more than 3
4. (a) b – a + 1
5. (b) both negative
6. (a) cannot both be positive
7. (c) c and a have the same sign
8. (a) has no linear term and the constant term is negative.
9. (d) more than 4
10. (b) $x^2 + 9x + 20$
11. (a) both negative

Very Short Answer :

1. 0, $ax^2 + bx + C$.
2. Since the quotient is zero, therefore

   deg p(x) < deg g(x)
3. No, as degree (x – 2) = degree (x + 3)
4. Sum of zeros = -3 + 4 = 1,

   Product of zeros = – 3 x 4 = -12

   ∴ Required polynomial = $x^2 - x - 12$
5. Let α,6 be the zeros of given polynomial.

   Then α + 6 = 5 3 ⇒ α = -1
6. Let α and -α be the roots of given polynomial.

   Then $\alpha + (-\alpha) = 0 \Rightarrow -\frac{b}{a} = 0 \Rightarrow b = 0$.
7. Let $f(x) = x^2 - 5x + 4$

   Then $f(3) = 3^2 - 5 \times 3 + 4 = -2$

   For f(3) = 0, 2 must be added to f(x).

8. No, for equal zeros, k = 0, 4 ⇒ k should be even.

9. Yes, because $-\frac{b}{a}$ = sum of zeros < 0, so that $\frac{b}{a}$ = 0 > 0. Also the product of the zeros = $\frac{c}{a}$ = 0 > 0.

10. Yes, because every quadratic polynomial has at the most two zeros.

11. No, $x^4 - 1$ is a polynomial intersecting the x-axis at exactly two points.

Short Answer :

1. Let one root of the given polynomial be α.

   Then the other root = -α

   Sum of the roots = (-α) + α = 0

   $$\Rightarrow -\frac{b}{a} = 0 \text{ or } -\frac{8k}{4} = 0 \text{ or } k = 0$$

2. Since – 3 is a zero of the given polynomial

   ∴ $(k - 1)(-3)^2 + k(-3) + 1 = 0$:

   ⇒ 9k – 9 – 3k + 1 = 0 ⇒ k = 4/3.

3. Put x = 1 in p(x)

   ∴ $p(1) = a(1)^2 - 3(a - 1) \times 1 - 1 = 0$

   ⇒ a – 3a + 3 – 1 = 0 ⇒ 2a = -2 ⇒ a = 1

4. Here, α + β = 5, αβ = 6

   = α + β – 3αβ = 5 – 3 x 6 = -13

5. $p(x) = 4x^2 - 12x + 9 = (2x - 3)+$

   For zeros, p(x) = 0

   ⇒ (2x – 3)(2x – 3) = 0 ⇒ x = $\frac{3}{2}$

6. Let y be subtracted from polynomial p(x)

   : $8x^4 + 14x^3 - 2x^2 + 7x - 8 - y$ is exactly divisible by g(x)

   Now,

$$
\begin{array}{r|l}
 & 2x^2 + 2x - 1 \\
\hline
4x^2 + 3x - 2 & 8x^4 + 14x^3 - 2x^2 + 7x - 8 - y \\
 & \underline{-\,8x^4 \pm 6x^3 \mp 4x^2} \\
 & 8x^3 + 2x^2 + 7x - 8 - y \\
 & \underline{-\,8x^3 \pm 6x^2 \mp 4x} \\
 & -4x^2 + 11x - 8 - y \\
 & \underline{\mp 4x^2 \mp 3x \pm 2} \\
 & 14x - 10 - y
\end{array}
$$

∵ Remainder should be 0.

∴ 14x – 10 – y = 0 or 14x – 10 = y or y = 14x – 10

∴ (14x – 10) should be subtracted from p(x) so that it will be exactly divisible by g(x)

7. By division algorithm, we have

f(x) = g(x) × q(x) + r(x)

= f(x) – r(x) = g(x) × q(x) ⇒ f(x) + {-r(x)} = g(x) × q(x)

Clearly, RHS is divisible by g(x). Therefore, LHS is also divisible by g(x). Thus, if we add –r(x) to f(x), then the resulting polynomial is divisible by g(x). Let us now find the remainder when f(x) is divided by g(x).

$$
\begin{array}{r|l}
 & 4x^2 - 6x + 22 \\
\hline
x^2 + 2x - 3 & 4x^4 + 2x^3 - 2x^2 + x - 1 \\
 & \underline{-\,4x^4 \pm 8x^3 \mp 12x^2} \\
 & -6x^3 + 10x^2 + x - 1 \\
 & \underline{\mp 6x^3 \mp 12x^2 \pm 18x} \\
 & 22x^2 - 17x - 1 \\
 & \underline{-\,22x^2 \pm 44x \mp 66} \\
 & -61x + 65
\end{array}
$$

∴ r(x) = -61x + 65 or -r(x) = 61x – 65

Hence, we should add –r(x) = 61x – 65 to f(x) so that the resulting polynomial is divisible by g(x).

8. We have,

$$\alpha+\beta=-\left(\frac{-7}{6}\right)=\frac{7}{6}; \quad \alpha\beta=\frac{2}{6}=\frac{1}{3}$$

9. Let $p(y) = 6y^2 - 7y + 2$

Now, $$\frac{1}{\alpha}+\frac{1}{\beta}=\frac{\alpha+\beta}{\alpha\beta}=\frac{7}{6\times\frac{1}{3}}=\frac{7}{2}$$

$$\frac{1}{\alpha}\times\frac{1}{\beta}=\frac{1}{\alpha\beta}=\frac{1}{\frac{1}{3}}=3$$

The required polynomial $= y^2-\frac{7}{2}y+3=\frac{1}{2}(2y^2-7y+6)$

10. Let α and β be the zeros of the polynomial. Then as per question $\beta = 7\alpha$

Now sum of zeros $= \alpha+\beta=\alpha+7\alpha=-\left(\frac{-8}{3}\right)$

$\Rightarrow \quad 8\alpha=\frac{8}{3} \quad$ or $\quad \alpha=\frac{1}{3}$

and $\quad \alpha\times\beta=\alpha\times7\alpha=\frac{2k+1}{3}$

$\Rightarrow \quad 7\alpha^2=\frac{2k+1}{3} \quad \Rightarrow \quad 7\left(\frac{1}{3}\right)^2=\frac{2k+1}{3} \quad \left(\because \alpha=\frac{1}{3}\right)$

$\Rightarrow \quad \frac{7}{9}=\frac{2k+1}{3} \quad \Rightarrow \quad \frac{7}{3}=2k+1$

$\Rightarrow \quad \frac{7}{3}-1=2k \quad \Rightarrow \quad k=\frac{2}{3}$

Long Answer :

1. Let $p(x) = x^3 - 4x^2 + 5x - 2$

On comparing with general polynomial px) $ax^3 + bx^2 + cx + d$, we get a = 1, b = -4, c = 5 and d = -2

Given zeros 2, 1, 1.

$\therefore p(2) = (2)^3 - 4(2)^2 + 5(2) - 2 = 8 - 16 + 10 - 2 = 0$

and $p(1) = (1)^3 - 4(1)^2 + 5(1) - 2 = 1 - 4 + 5 - 2 = 0$

Hence, 2, 1 and I are the zeros of the given cubic polynomial.

Again, consider α = 2, β = 1, γ = 1

Mentor DEDICATED ACADEMY PVT LTD NEET I JEE I FOUNDATION I BOARD

∴ α + 13 + y = 2 + 1 + 1 = 4

and $\alpha + \beta + \gamma = \frac{-(\text{Coefficient of } x^2)}{\text{Coefficient of } x^3} = \frac{-b}{a} = \frac{-(-4)}{1} = 4$

$\alpha\beta + \beta\gamma + \gamma\alpha = (2)(1) + (1)(1) + (1)(2) = 2 + 1 + 2 = 5$

and $\alpha\beta + \beta\gamma + \gamma\alpha = \frac{\text{Coefficient of } x}{\text{Coefficient of } x^3} = \frac{c}{a} = \frac{5}{1} = 5$

$\alpha\beta\gamma = (2)(1)(1) = 2$

and $\alpha\beta\gamma = \frac{-(\text{Constant term})}{\text{Coefficient of } x^3} = \frac{-d}{a} = \frac{-(-2)}{1} = 2$

2. Let the cubic polynomial be $p(x) = ax^3 + bx^2 + cx + d$. Then

Sum of zeros $= \frac{-b}{a} = 2$

Sum of the products of zeros taken two at a time $= \frac{c}{a} = -7$

and product of the zeros $= \frac{-d}{a} = -14$

$\Rightarrow \quad \frac{b}{a} = -2, \quad \frac{c}{a} = -7, \quad -\frac{d}{a} = -14 \quad$ or $\quad \frac{d}{a} = 14$

$\therefore \quad p(x) = ax^3 + bx^2 + cx + d \quad \Rightarrow \quad p(x) = a\left[x^3 + \frac{b}{a}x^2 + \frac{c}{a}x + \frac{d}{a}\right]$

$p(x) = a[x^3 + (-2)x^2 + (-7)x + 14] \Rightarrow p(x) = a[x^3 - 2x^2 - 7x + 14]$

For real value of a = 1, $p(x) = x^3 - 2x^2 - 7x + 14$

3. Let α, β and γ be the zeros of polynomial (fx) such that αβ = 12.

We have, $\alpha + \beta + \gamma = \frac{-b}{a} = \frac{-(-5)}{1} = 5$

$\alpha\beta + \beta\gamma + \gamma\alpha = \frac{c}{a} = \frac{-2}{1} = -2 \quad$ and $\quad \alpha\beta\gamma = \frac{-d}{a} = \frac{-24}{1} = -24$

Putting $\alpha\beta = 12$ in $\alpha\beta\gamma = -24$, we get

$12\gamma = -24 \quad \Rightarrow \quad \gamma = -\frac{24}{12} = -2$

Now, α + β + γ = 5 α + β – 2 = 5

= α + β = 7 a = 7 – β

= (7 – β) β =12 ⇒ 7β – β^2 – 12

= β^2 + 7β + 12 = 0 ⇒ β^2 – 3β – 4β + 12 = O

= β = 4 or β = 3

$\beta = 4$ or $\beta = 3$

$\therefore \alpha = 3$ or $\alpha = 4$

4. Let $f(x) = x^3 - kx^2 + 13x - 21$

Then, $f\left(\frac{1}{2}\right) = -21 \Rightarrow \left(\frac{1}{2}\right)^3 - k\left(\frac{1}{2}\right)^2 + 13\left(\frac{1}{2}\right) - 21 = -21$

or $\frac{1}{8} - \frac{1}{4}k + \frac{13}{2} - 21 + 21 = 0$ or $\frac{k}{4} = \frac{53}{8} \Rightarrow k = \frac{53}{2}$

$\therefore \quad f(x) = x^3 - \frac{53}{2}x^2 + 13x - 21$

Now, $f(x) = q(x)(2x - 1) - 21$

$\Rightarrow \quad x^3 - \frac{53}{2}x^2 + 13x - 21 = q(x)(2x - 1) - 21$

$\Rightarrow \quad \left(x^3 - \frac{53}{2}x^2 + 13x\right) \div (2x - 1) = q(x)$

$$
\begin{array}{r|l}
 & \frac{1}{2}x^2 - 13x \\
\hline
2x - 1 & x^3 - \frac{53}{2}x^2 + 13x \\
 & \underline{x^3 \mp \frac{1}{2}x^2} \\
 & -26x^2 + 13x \\
 & \underline{\mp 26x^2 \pm 13x} \\
 & 0
\end{array}
$$

i.e., $x^3 - \frac{53}{2}x^2 + 13x = (2x - 1)\left(\frac{1}{2}x^2 - 13x\right) = \frac{1}{2}x(2x - 1)(x - 26)$

For zeros, $x^3 - \frac{53}{2}x^2 + 13x = 0 \Rightarrow \frac{1}{2}x(2x - 1)(x - 26) = 0 \Rightarrow x = 0, \frac{1}{2}, 26$

5.

Since two zeros are $\sqrt{\frac{5}{3}}$ and $-\sqrt{\frac{5}{3}}$, so $\left(x-\sqrt{\frac{5}{3}}\right)\left(x+\sqrt{\frac{5}{3}}\right)=x^2-\frac{5}{3}$ is a factor of the given polynomial.

Now, we divide the given polynomial by $\left(x^2-\frac{5}{3}\right)$ to obtain other zeros.

$$
\begin{array}{r|l}
 & 3x^2+6x+3 \\
\hline
x^2-\frac{5}{3} & 3x^4+6x^3-2x^2-10x-5 \\
 & \underline{-3x^4 \qquad \mp 5x^2} \\
 & 6x^3+3x^2-10x \\
 & \underline{-6x^3 \qquad \mp 10x} \\
 & 3x^2-5 \\
 & \underline{-3x^2 \mp 5} \\
 & 0
\end{array}
$$

So, $\quad 3x^4+6x^3-2x^2-10x-5=\left(x^2-\frac{5}{3}\right)(3x^2+6x+3)$

Now, $\quad 3x^2+6x+3=3(x^2+2x+1)=3(x+1)^2=3(x+1)(x+1)$

So its zeros are $-1, -1$.

Thus, all the zeros of given polynomial are $\sqrt{5/3}, -\sqrt{5/3}, -1$ and -1.

6. The given polynomial is $f(x) = (6x^3 + \sqrt{2}x^2 - 10x - 4\sqrt{2})$. Since $\sqrt{2}$ is the zero of f(x), it follows that $(x - \sqrt{2})$ is a factor of f(x).

On dividing f(x) by $(x - \sqrt{2})$, we get

$$
\begin{array}{r|l}
 & 6x^2+7\sqrt{2}x+4 \\
\hline
x-\sqrt{2} & 6x^3+\sqrt{2}x^2-10x-4\sqrt{2} \\
 & \underline{-6x^3 \mp 6\sqrt{2}x^2} \\
 & 7\sqrt{2}x^2-10x \\
 & \underline{-7\sqrt{2}x^2 \mp 14x} \\
 & 4x-4\sqrt{2} \\
 & \underline{\mp 4x \mp 4\sqrt{2}} \\
 & 0
\end{array}
$$

$\therefore \quad f(x)=0 \Rightarrow (x-\sqrt{2})(6x^2+7\sqrt{2}x+4)=0 \Rightarrow (x-\sqrt{2})(3\sqrt{2}x+4)(\sqrt{2}x+1)=0$

$x-\sqrt{2}=0, \quad 3\sqrt{2}x+4=0, \quad \sqrt{2}x+1=0$

Hence, $x=\sqrt{2}, x=-\frac{2\sqrt{2}}{3}, x=\frac{-\sqrt{2}}{2}$ and All zeros of $f(x)$ are $\sqrt{2}, \frac{-2\sqrt{2}}{3}, \frac{-\sqrt{2}}{2}$.

7. ∵ p(x) = 6x3 + 3x2 – 5x + 1 so a = 6, b = 3, c = -5, d = 1

∴ α, β and γ are zeros of the polynomial p(x).

$\therefore \quad \alpha + \beta + \gamma = \frac{-b}{a} = \frac{-3}{6} = \frac{-1}{2}$

$\alpha\beta + \alpha\gamma + \beta\gamma = \frac{c}{a} = \frac{-5}{6}$ and $\alpha\beta\gamma = \frac{-d}{a} = \frac{-1}{6}$

Now $\alpha^{-1} + \beta^{-1} + \gamma^{-1} = \frac{1}{\alpha} + \frac{1}{\beta} + \frac{1}{\gamma} = \frac{\beta\gamma + \alpha\gamma + \alpha\beta}{\alpha\beta\gamma} = \frac{-5/6}{-1/6} = 5$

8. If α, β, γ are in AP., then,

$\beta - \alpha = \gamma + \beta \Rightarrow 2\beta = \alpha + \gamma$

$\alpha + \beta + \gamma = -\frac{b}{a} = \frac{-(-12)}{1} = 12 \Rightarrow \alpha + \gamma = 12 - \beta$ ..... (i)

From (i) and (ii)

$2\beta = 12 - \beta$ or $3\beta = 12$ or $\beta = 4$

Putting the value of β in (i), we have

$8 = a + \gamma$

$\alpha\beta\gamma = -\frac{d}{a} = \frac{-(-28)}{1} = 28$ ..... (iii)

$(\alpha\gamma)\ 4 = 28$ or $\alpha\gamma = 7$ or $\gamma = 7\alpha$ ..... (iv)

Putting the value of $\gamma = 7\alpha$ in (iii), we get

$\Rightarrow 8 = \alpha + \frac{7}{\alpha} \Rightarrow 8\alpha = \alpha^2 + 7$

$\Rightarrow \alpha^2 - 8\alpha + 7 = 0 \Rightarrow \alpha^2 - 7\alpha - 1\alpha + 7 = 0$

$\Rightarrow \alpha(\alpha - 7) - 1(\alpha - 7) = 0 \Rightarrow (\alpha - 1)(\alpha - 7) = 0$

$\Rightarrow \alpha = 1$ or $\alpha = 7$

Putting $\alpha = 1$ in (*iv*), we get	Putting $\alpha = 7$ in (*iv*), we get
$\gamma = \frac{7}{1}$	; $\gamma = \frac{7}{7}$
or $\gamma = 7$	or $\gamma = 1$
and $\beta = 4$	and $\beta = 4$
$\therefore$ zeros are 1, 7, 4.	$\therefore$ zeros are 7, 4, 1.

Case Study Answers:

1. **Answer :**

i. (b) Quadratic

Solution:

Since, the given graph is parabolic is shape, therefore it will represent a quadratic polynomial.

[∵ Graph of quadratic polynomial is parabolic in shape)

ii. (c) -1, 5

Solution:

Since, the graph cuts the x-axis at -1, 5. So the polynomial has 2 zeroes i.e., -1 and 5.

iii. (a) 4

Solution:

Sum of zeroes = -1 + 5 = 4

iv. (c) 3

Solution:

Since α and β are zeroes of the given polynomial and β > α, β > α,

∴ α = -1 ∴ α = -1 and β = 5β = 5

∴ |8α + β| = |8(-1) + 5| = | -8 + 5| = |-3| = 3.

∴|8α + β|=|8(−1)+5|=|−8+5|=|−3|=3.

v. (d) $-x^2 + 4x + 5$

Solution:

Since the zeroes of the given polynomial are -1 and 5.

∴ Required polynomial p(x)

$= k^2 \{x^2 - (-1 + 5)x + (-1)(5)\} = k(x^2 - 4x - 5)$

For k = -1, we get,

$p(x) = -x^2 + 4x + 5$, which is the required polynomial.

2. Answer :

i. (b) Parabolic.

Solution:

Graph of a quadratic polynomial is a parabolic in shape.

ii. (c) $x^2 - 36$

Solution:

Since the graph of the polynomial cuts the x-axis at (-6, 0) and (6, 0). So, the zeroes of polynomial are -6 and 6.

∴ Required polynomial is

$p(x) = x^2 - (-6 + 6)x + (-6)(6) = x^2 - 36$

iii. (c) 2

Solution:

We have, $p(x) = x^2 - 36$

Now, $p(6) = 6^2 - 36 = 36 - 36 = 0$

iv. (b) -2

Solution:

Let $f(x) = x^2 + 2x - 3$. Then,

$$\text{Sum of zeroes} = -\frac{\text{coefficient of x}}{\text{coefficient of x}^2}$$

$$= -\frac{(2)}{1} = -2$$

v. (d) −53−53

Solution:

The given polynomial is $at^2 + 5t + 3a$

Given, sum of zeroes = product of zeroes

$$\Rightarrow \frac{-5}{a} = \frac{3a}{a}$$

$$\Rightarrow a = \frac{-5}{3}$$

Assertion Reason Answer-

1. (d) Assertion (A) is false but reason (R) is true.
2. (a) Both assertion (A) and reason (R) are true and reason (R) is the correct explanation of assertion (A).